Year 2 Spring 2 Maths Activity Mat 4

Section 1

Filipe has 50p. He buys a comic for 15p. How much change does he get?

Section 2

12 is ☐ more than 8.

Section 3

Which 2D shape has three corners?

Section 4

Underline the tens.

17 **53** **41**

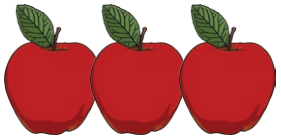

Section 5

If one apple weighs 20g, how much would three apples weigh?

Section 6

What is $\frac{1}{2}$ of 6?

Section 7

What is the next month?

August, September, October,

Section 8

How long is the line?

Year 2 Spring 2 Maths Activity Mat 4 Answers

Section 1

Filipe has 50p. He buys a comic for 15p. How much change does he get?

35p

Section 2

12 is **4** more than 8.

Section 3

Which 2D shape has three corners?

triangle

Section 4

Underline the tens.

<u>1</u>7 **<u>5</u>3** **<u>4</u>1**

Section 5

If one apple weighs 20g, how much would three apples weigh?

60g

Section 6

What is $\frac{1}{2}$ of 6?

3

Section 7

What is the next month?

August, September, October,

November

Section 8

How long is the line?

3cm

Year 2 Spring 2 Maths Activity Mat 4

Section 1

Harriet has £1. She buys a drink for 65p. How much change does she get?

Section 2

32 is ☐ more than 17.

Section 3

Which 2D shape has five corners?

Section 4

Underline the tens.

24 **316** **59**

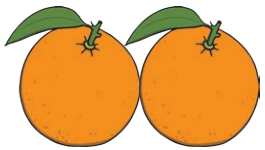

Section 5

If one orange weighs 40g, how much would two oranges weigh?

Section 6

What is $\frac{1}{2}$ of 14?

Section 7

What is the previous month?

☐, April, May, June

Section 8

How long would two lines be?

Year 2 Spring 2 Maths Activity Mat 4 Answers

Section 1

Harriet has £1. She buys a drink for 65p. How much change does she get?

35p

Section 2

32 is **15** more than 17.

Section 3

Which 2D shape has five corners?

pentagon

Section 4

Underline the tens.

<u>2</u>4 **3<u>1</u>6** **<u>5</u>9**

Section 5

If one orange weighs 40g, how much would two oranges weigh?

80g

Section 6

What is $\frac{1}{2}$ of 14?

7

Section 7

What is the previous month?

March, April, May, June

Section 8

How long would two lines be?

8cm

Year 2 Spring 2 Maths Activity Mat 4

Section 1

Boris had 50p. He gets a 20p, 5p and 2p coin as change. How much did he spend?

Section 2

63 is ☐ more than 39.

Section 3

What 2D shape has 3 corners?

Section 4

Underline the tens.

238 **149** **762**

Section 5

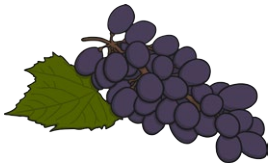

If three grapes weigh 15g, how much would one grape weigh?

Section 6

What is $\frac{1}{2}$ of 24?

Section 7

What is the next month in the sequence?

July, October, January,

Section 8

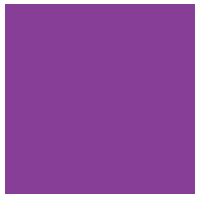

Measure all the sides of the square. How far is it all the way round the shape?

Year 2 Spring 2 Maths Activity Mat 4 Answers

Section 1

Boris had 50p. He gets a 20p, 5p and 2p coin as change. How much did he spend?

23p

Section 2

63 is **24** more than 39.

Section 3

What 2D shape has 3 corners?

triangle

Section 4

Underline the tens.

238 **149** **762**

Section 5

If three grapes weigh 15g, how much would one grape weigh?

5g

Section 6

What is $\frac{1}{2}$ of 24?

12

Section 7

What is the next month in the sequence?

July, October, January,

April

Section 8

Measure all the sides of the square. How far is it all the way round the shape?

10cm